Order decimals

1 Here are four numbers on place value charts.

a) What number is represented in each place value chart?

A

Ones	Tenths	Hundredths
1 1 1	0.1	0.01 0.01 0.01 0.01

B

Ones	Tenths	Hundredths
1 1 1 1	0.1	0.01 0.01 0.01 0.01

C

Ones	Tenths	Hundredths
1 1 1	0.1	0.01 0.01 0.01 0.01 0.01

D

Ones	Tenths	Hundredths
1 1 1	0.1 0.1	0.01 0.01 0.01

b) Write the numbers in ascending order.

smallest greatest

2 **a)** Write digits to show the number represented in each place value chart.

O	Tths	Hths
1	0.1 0.1 0.1 0.1	0.01 0.01

O	Tths	Hths
1 1		0.01 0.01 0.01 0.01 0.01 0.01

O	Tths	Hths
1 1	0.1 0.1 0.1	

O	Tths	Hths
1	0.1 0.1 0.1	0.01 0.01 0.01

b) Write the numbers in ascending order.

3 Write the numbers in descending order.

1.42 **4.12** **1.24** **2.41**

4 Teddy's teacher asks him to put some numbers in ascending order.

Here is his answer.

0.64 12.7 2.83

Do you agree with Teddy? _____

Talk about it with a partner.

© White Rose Maths 2020

5

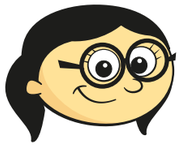

Annie and Dexter are comparing the decimals 4.12 and 4.8

Annie

4.12 is greater than 4.8, because 12 is bigger than 8

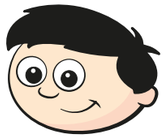

Dexter

4.12 is smaller than 4.8, because 12 hundredths is less than 8 tenths.

Who do you agree with? _____

Explain your answer.

6 Write < or > to complete the statements.

Decide whether the numbers are ascending or descending in each part.

a) 3.2 ◯ 3.8 ◯ 3.9 _____

b) 0.41 ◯ 0.38 ◯ 0.25 _____

c) 4.2 ◯ 4.17 ◯ 4.085 _____

7 Write the numbers in ascending order.

a) 2.38 0.97 1.45 1.81

_____

b) 0.64 0.7 0.09 0.46

_____

c) 12.3 2 7.83 0.99

_____

8 Tommy, Ron, Amir, Dora and Eva have measured their heights.

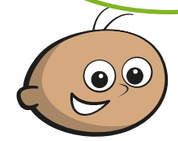

Tommy

My height is 145 cm.

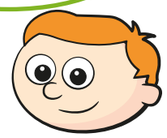

Ron

I am 1.4 m tall.

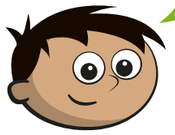

Amir

I am 10 cm taller than Ron.

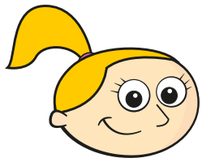

Eva

I am 146 cm tall.

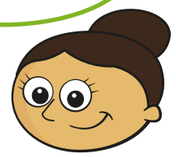

Dora

My height is 1.38 m.

Write the children's names in order from shortest to tallest.

_____

9 Here are two lists of numbers.

Use the digits 0 to 9 once each to complete the lists.

ascending order	__.4__	__.41	7.__9	__.41
descending order	__.41	7.__9	__.41	__.4__

Compare answers with a partner.

Is there more than one way to complete each list?

© White Rose Maths 2020